Name: _____

The Staff and the Treble Clef

Music is written on five lines called the **staff**.

Draw lines between the dots to make a musical staff!

A **clef** is given at the beginning of each staff.

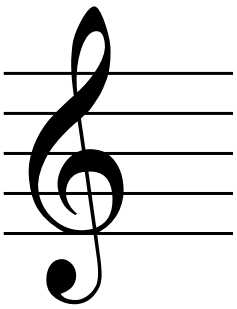

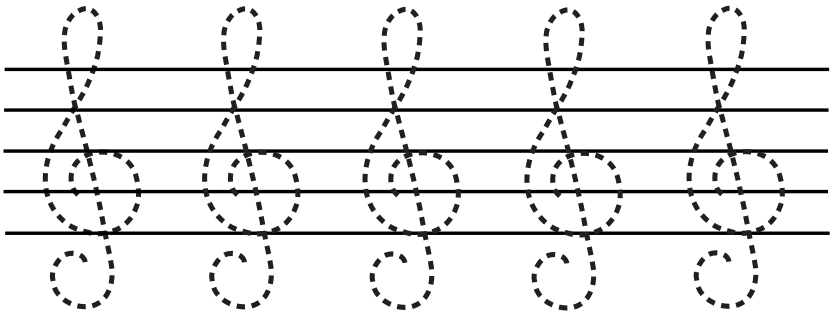

On the staff below, trace the **treble clefs.**

Now, try drawing five of your own **treble clefs**.

Staff Lesson 1

The **treble clef** circles the note G. The treble clef is used for **higher** notes.

On the staff below, trace the **G notes**.

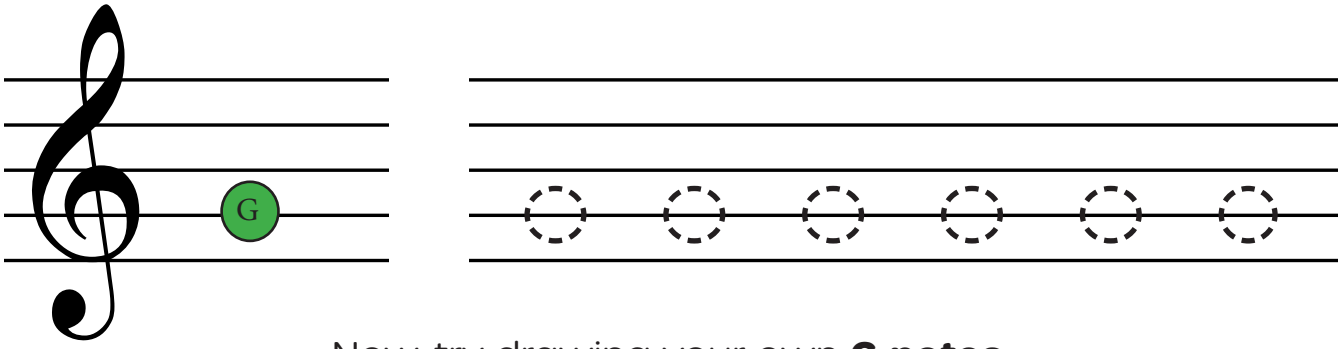

Now, try drawing your own **G notes**.

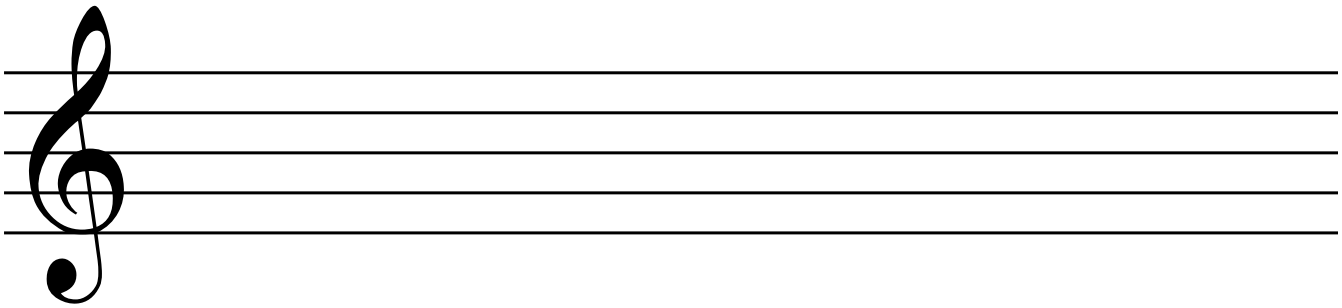

The Staff and the Treble Clef: Assess

Music is written on five lines called the _____.

Staff **Stick** **Clef**

A _____ is given at the beginning of each staff.

Letter **Clef** **Circle**

The _____ clef circles the note G.

Treble **Bass** **Alto**

The treble clef is used for _____ notes.

Lower **Serious** **Higher**

The treble clef circles the note _____.

F **G** **A**

Staff Lesson 2

Name: _____

Notes on the Lines

The lines of the staff are numbered from the **bottom** to the **top**.

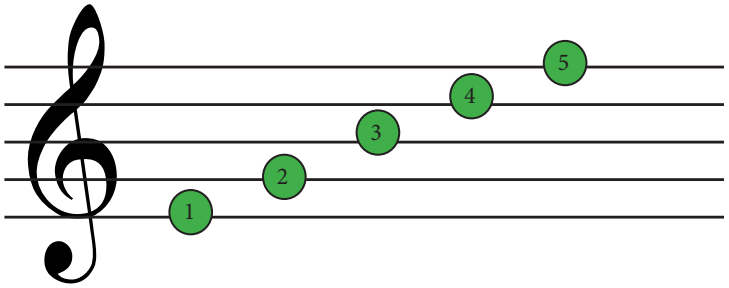

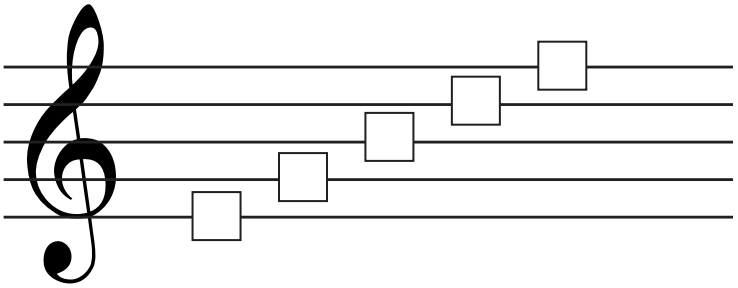

Write the numbers of the lines in the boxes below.

Your hand has five fingers just like the **staff has five lines**.
Draw an arrow from the hand staff to the correct dotted line.
Trace the dotted lines of the staff and draw notes on each line.

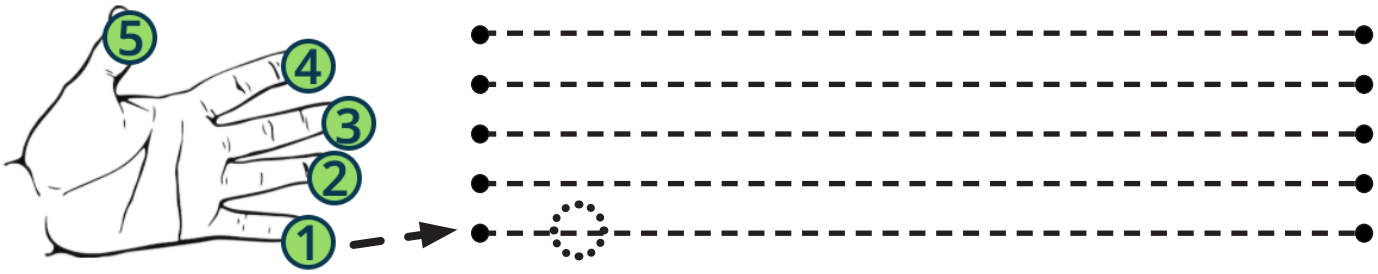

Name the correct line the note is on.

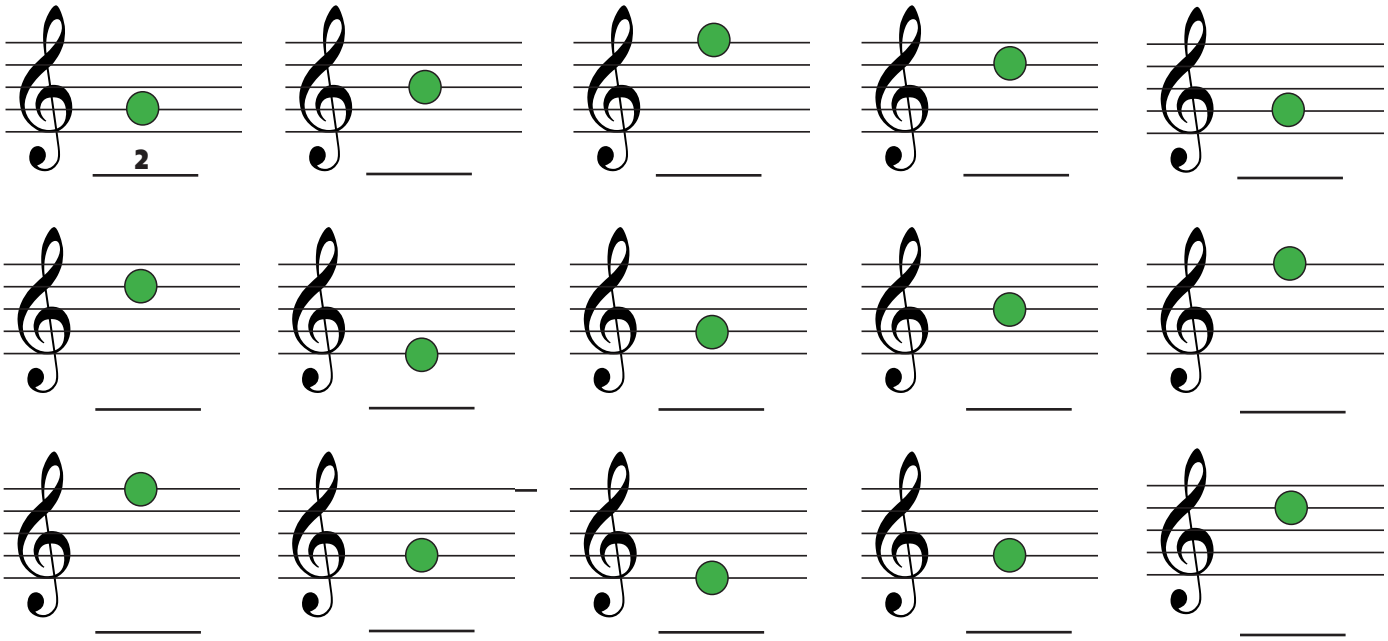

Staff Lesson 2

Place a note on the correct line.

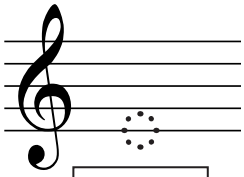
Line 1

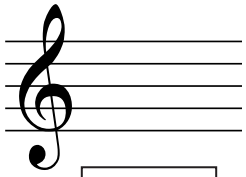
Line 5

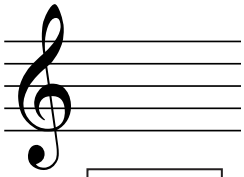
Line 3

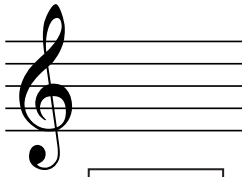
Line 5

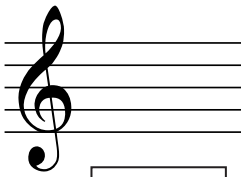
Line 2

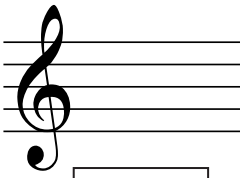
Line 4

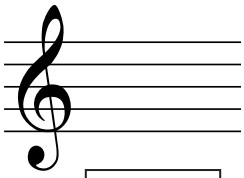
Line 2

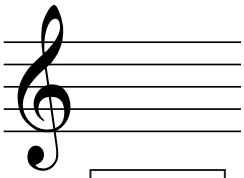
Line 1

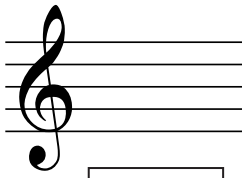
Line 4

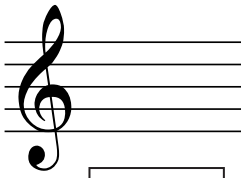
Line 3

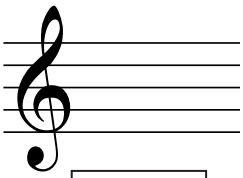
Line 3

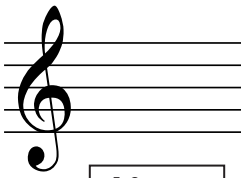
Line 1

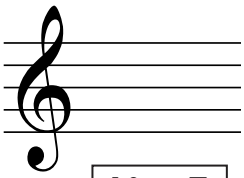
Line 5

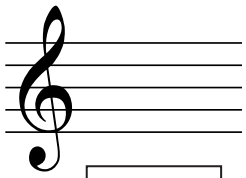
Line 2

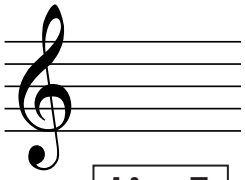
Line 5

The notes on the lines are E, G, B, D, F.

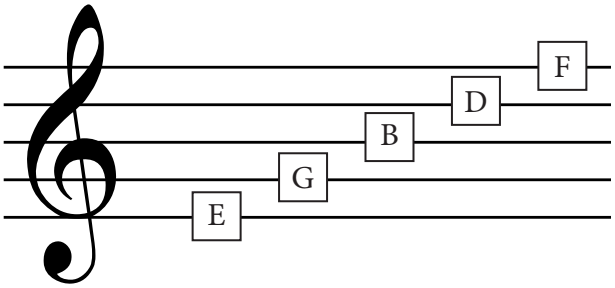

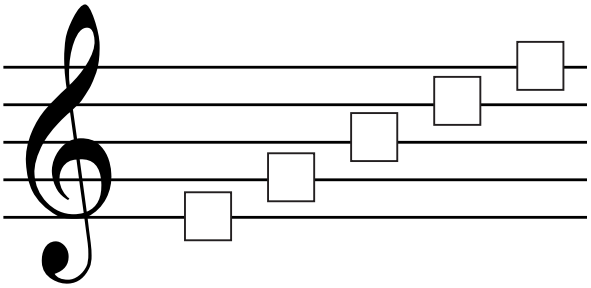

Write the correct name in the boxes for each note on the lines.

You can remember the notes on the lines with this saying:
Every **G**ood **B**aby **D**eserves **F**udge

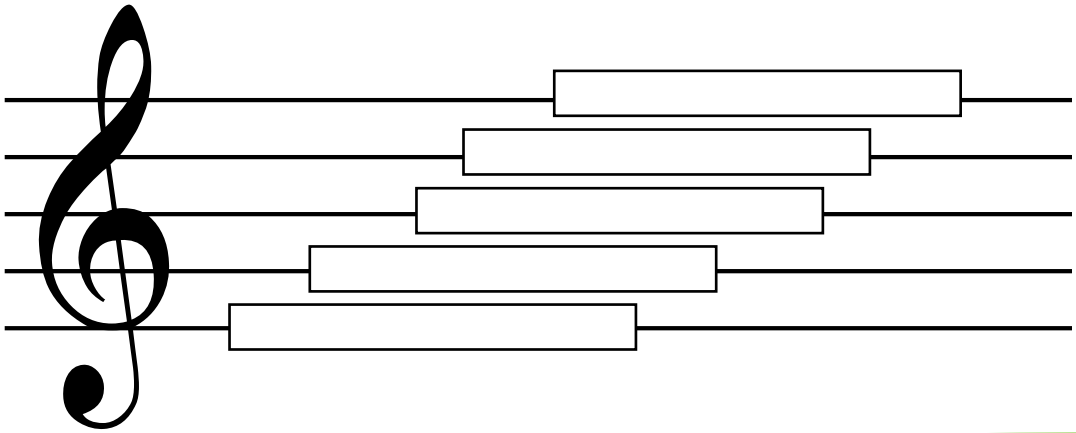

Try writing your own in the spaces below!

Staff Lesson 2

Number the lines.

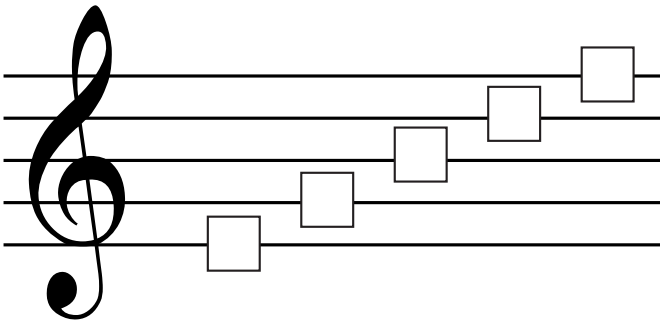

Name the notes on the lines.

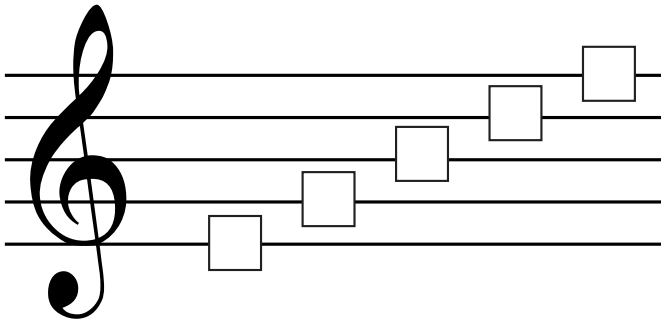

Draw the note on the correct line.

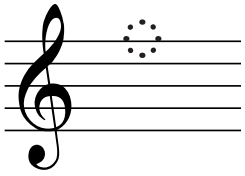

F

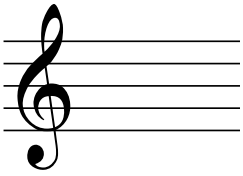

E

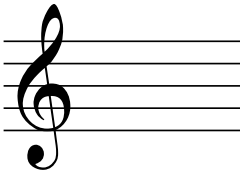

G

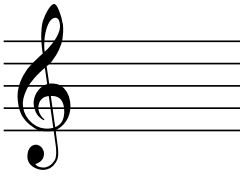

F

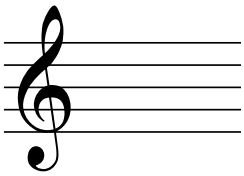

D

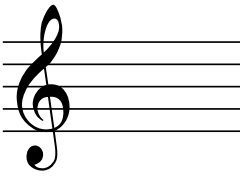

B

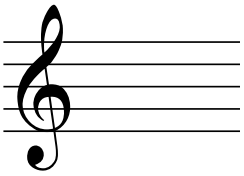

D

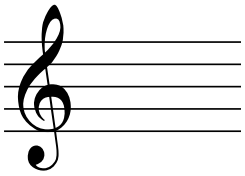

B

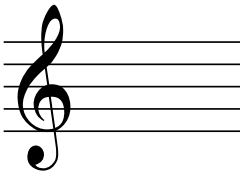

E

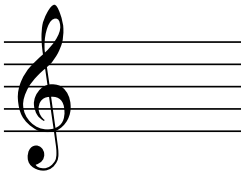

G

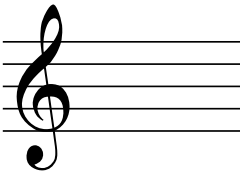

G

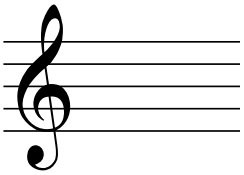

E

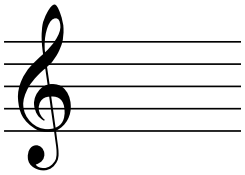

D

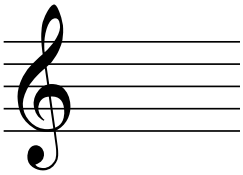

F

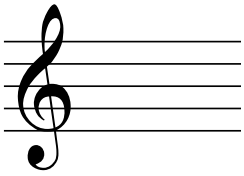

B

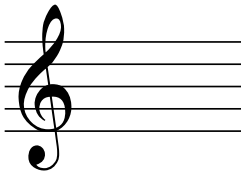

B

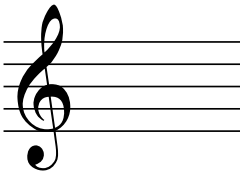

F

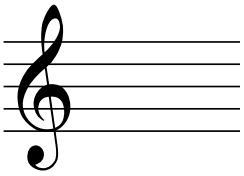

E

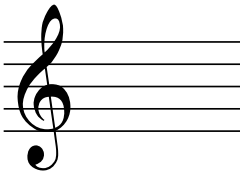

D

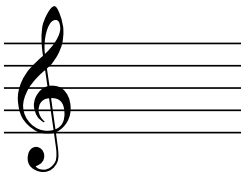

G

Staff Lesson 2 Practice

Choose the correct word spelled out of the notes on the staff.

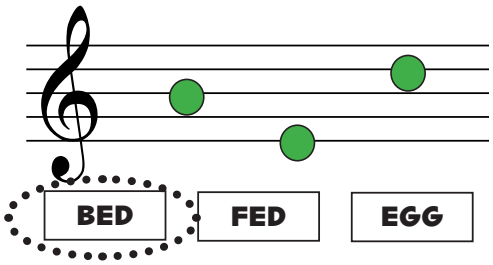

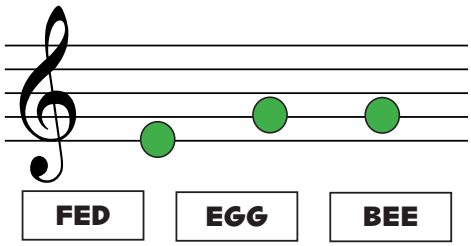

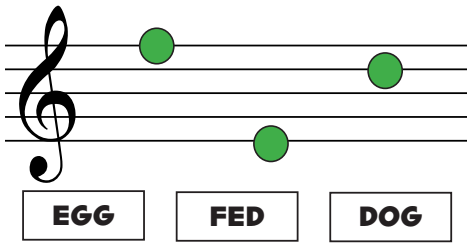

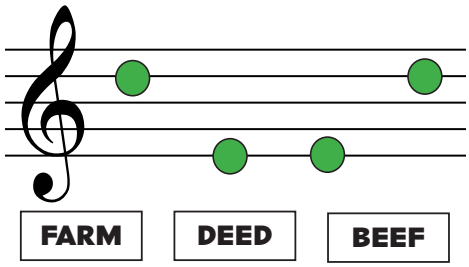

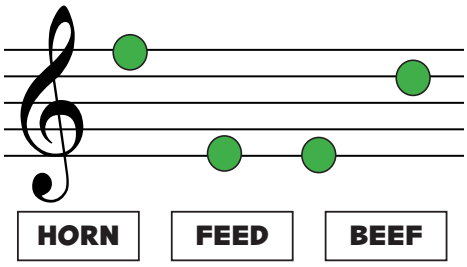

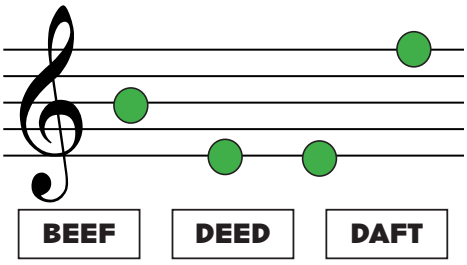

Spell words out of the notes on the staff.

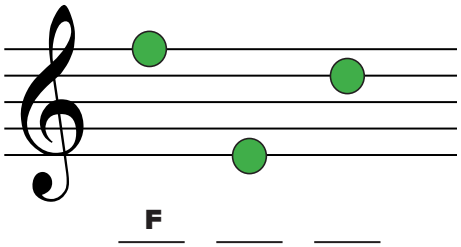

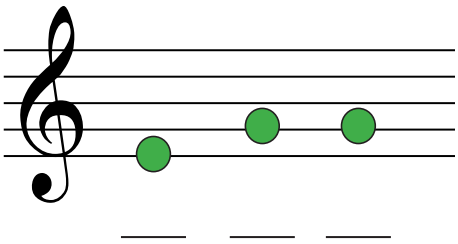

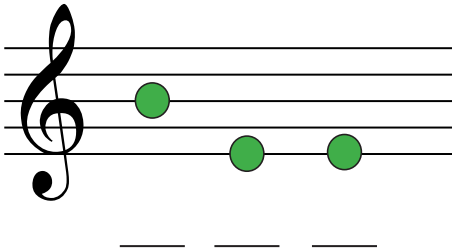

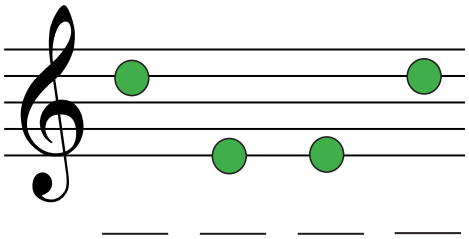

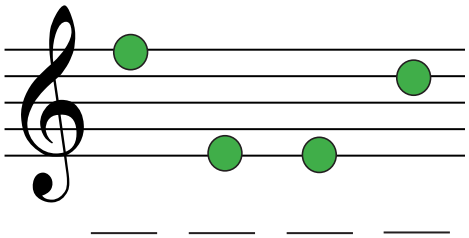

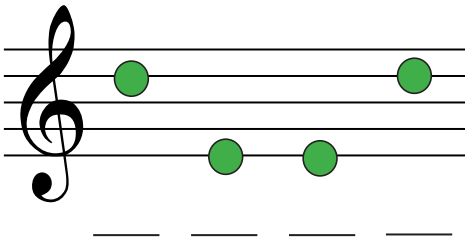

Write out the notes that spell the word below the staff.

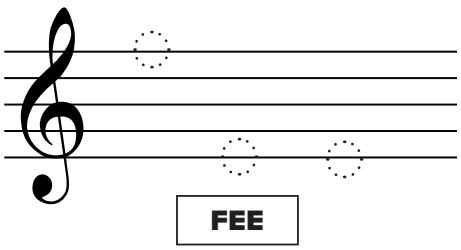

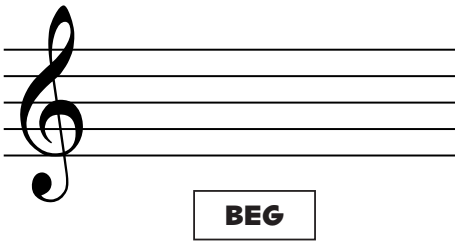

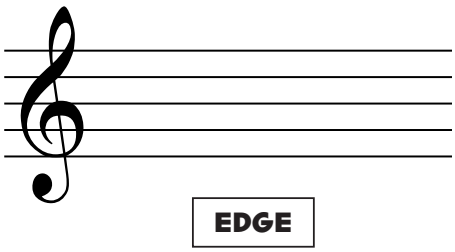

Staff Lesson 2

Assess

Name the notes on the lines of the treble staff.

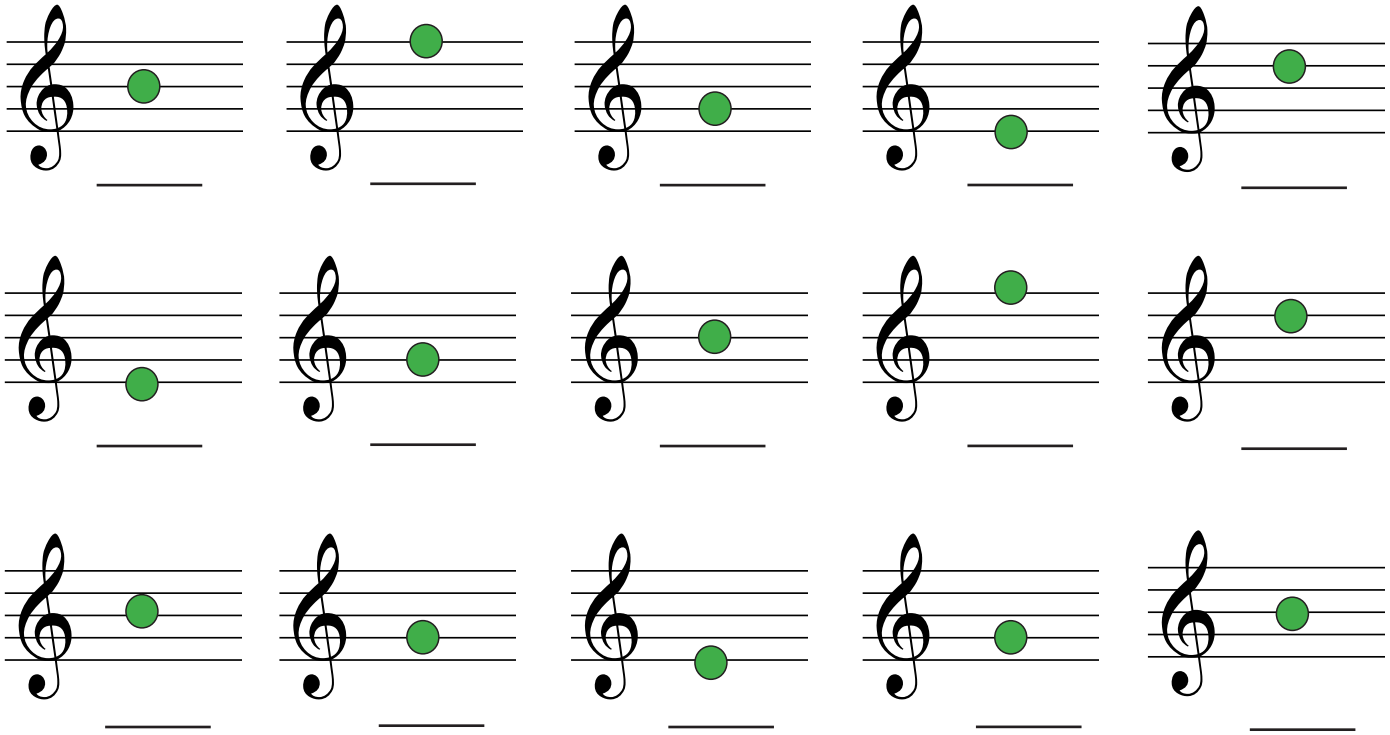

Draw the notes on the correct lines.

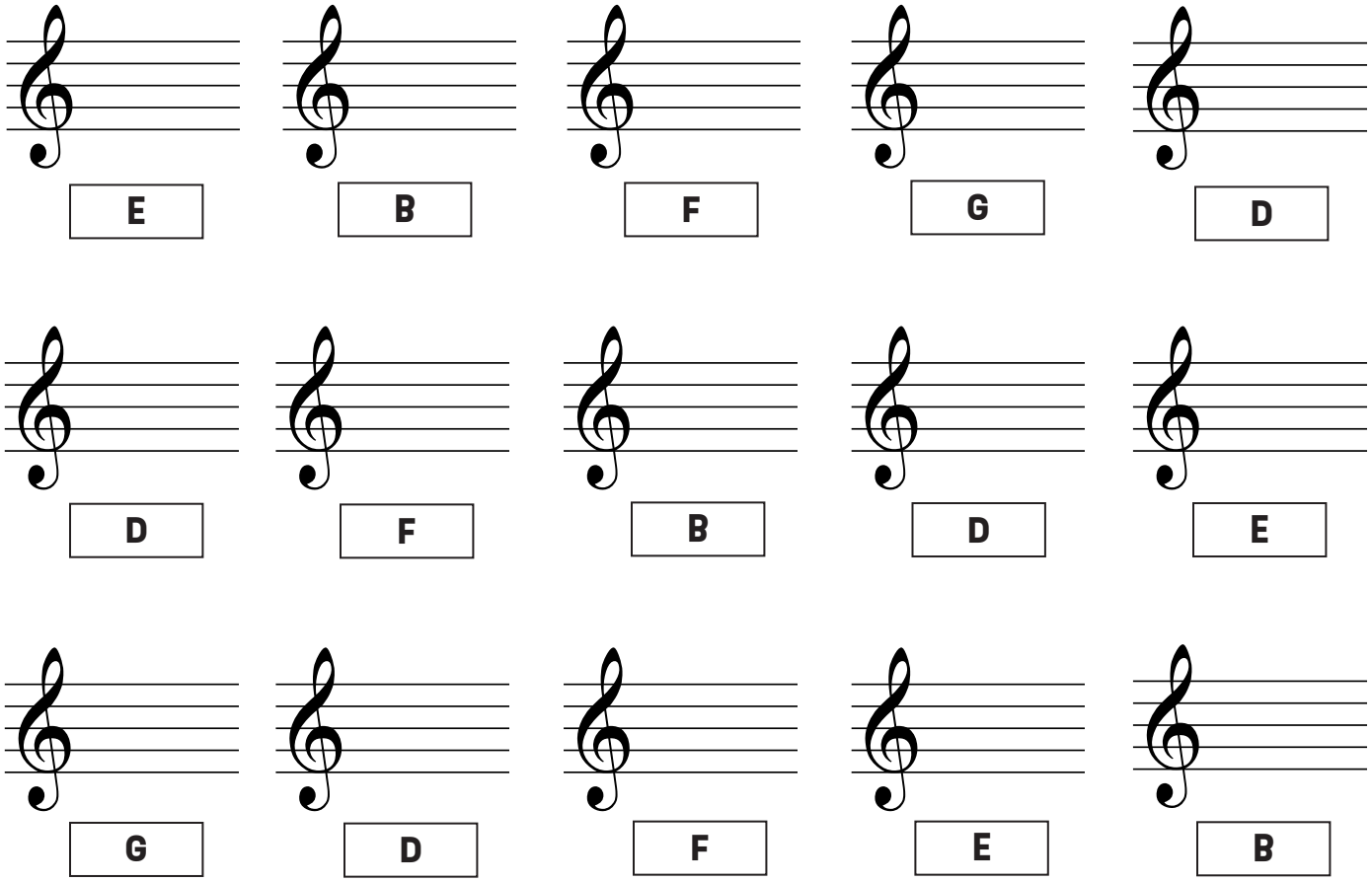

Name: _____

Notes in Spaces

The spaces of the staff are numbered from the **bottom** to the **top**.

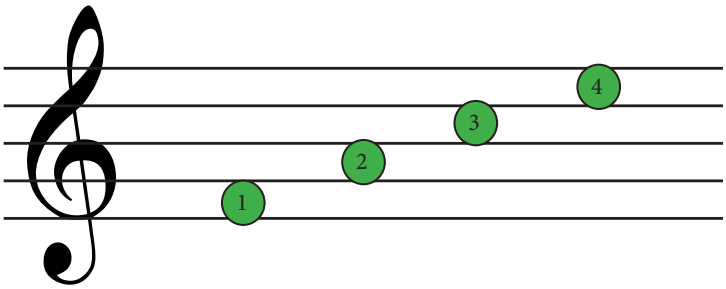

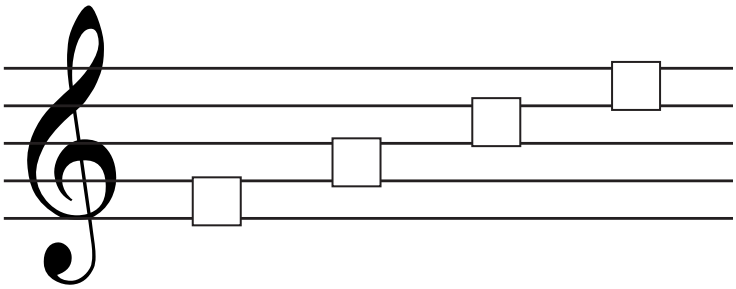

Write the numbers of the spaces in the boxes below.

Your hand has four spaces between fingers just like the **staff has four spaces**
Draw an arrow from the hand staff to the correct space.
Trace the dotted lines of the staff and draw notes in each space.

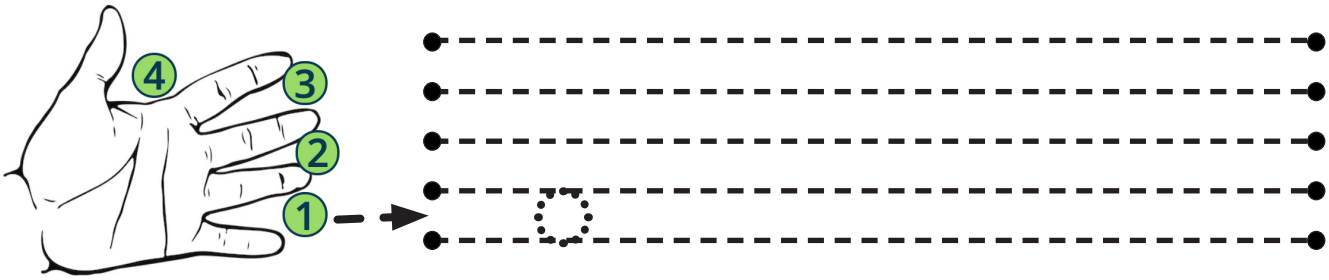

Name the correct space the note is on.

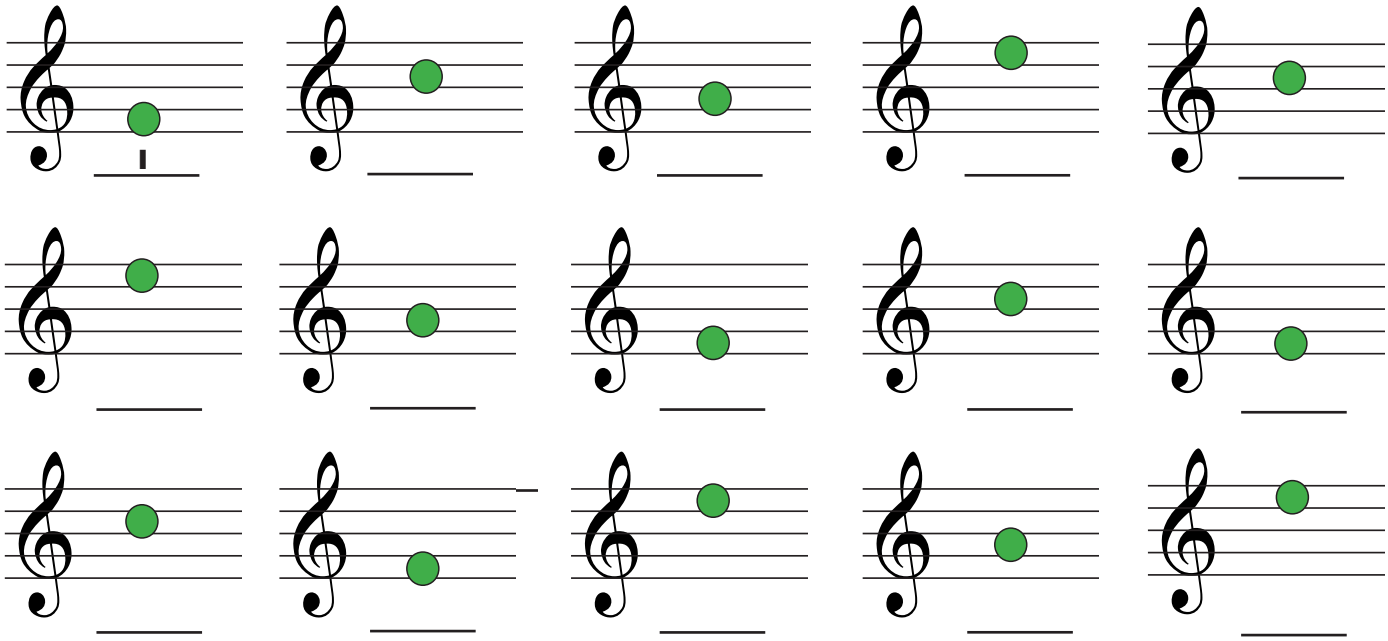

Staff Lesson 3

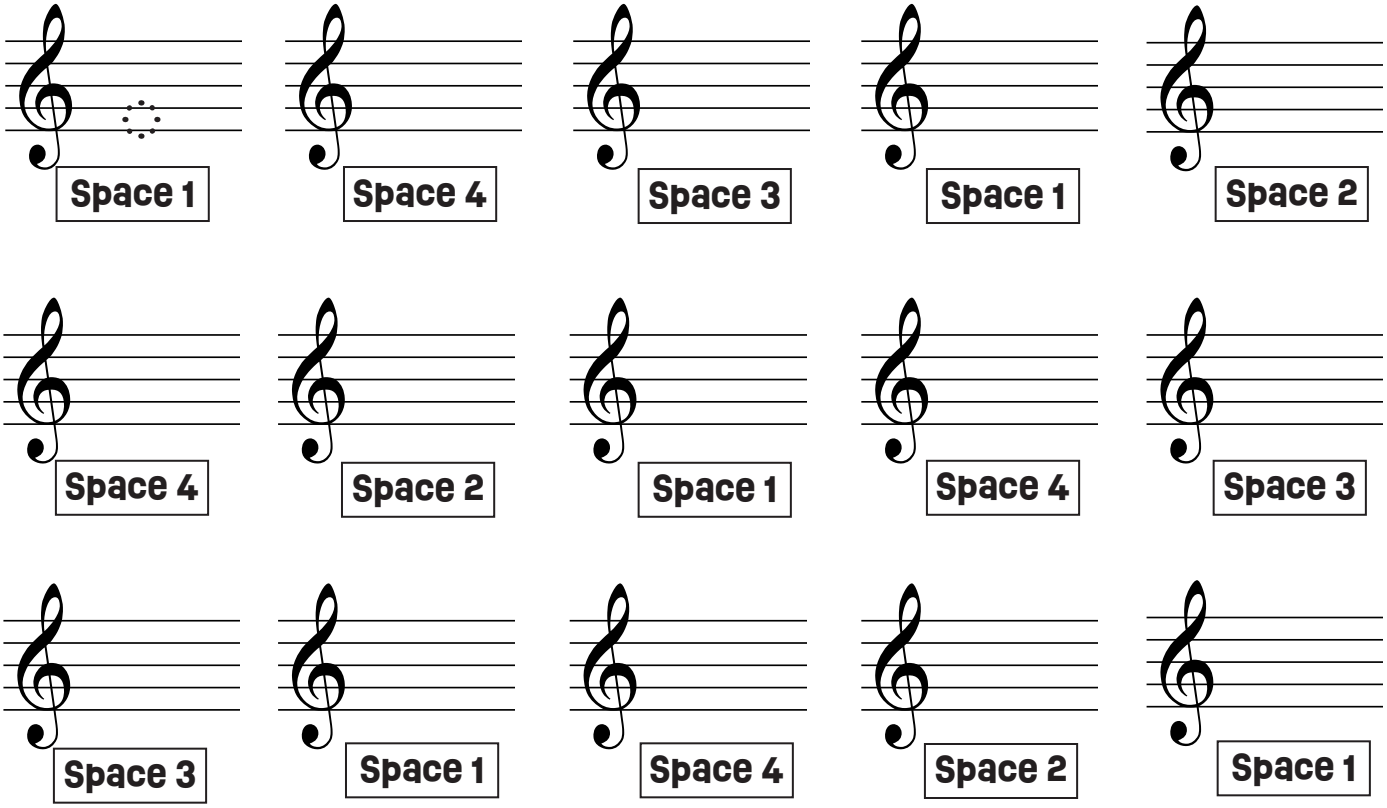

Place a note on the correct space.

The notes on the lines are F, A, C, E.

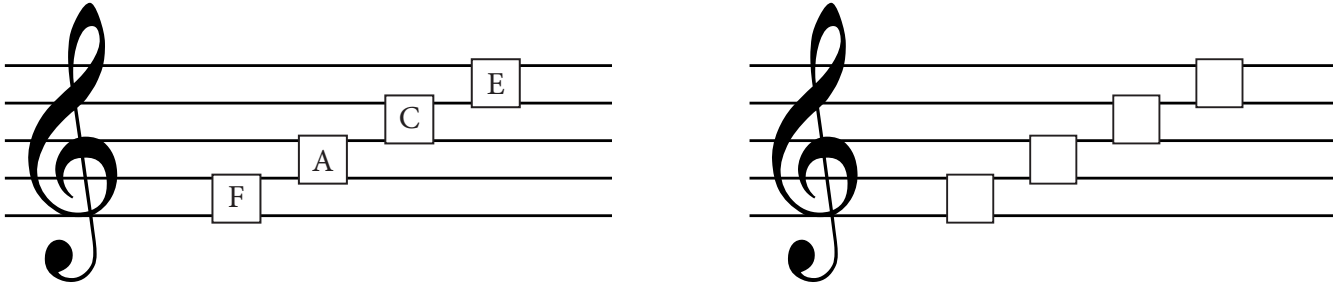

Write the correct name in the boxes for each note on the spaces.

You can remember the notes in the spaces because they spell **FACE**.
Try making up your own saying to remember FACE in the spaces below!

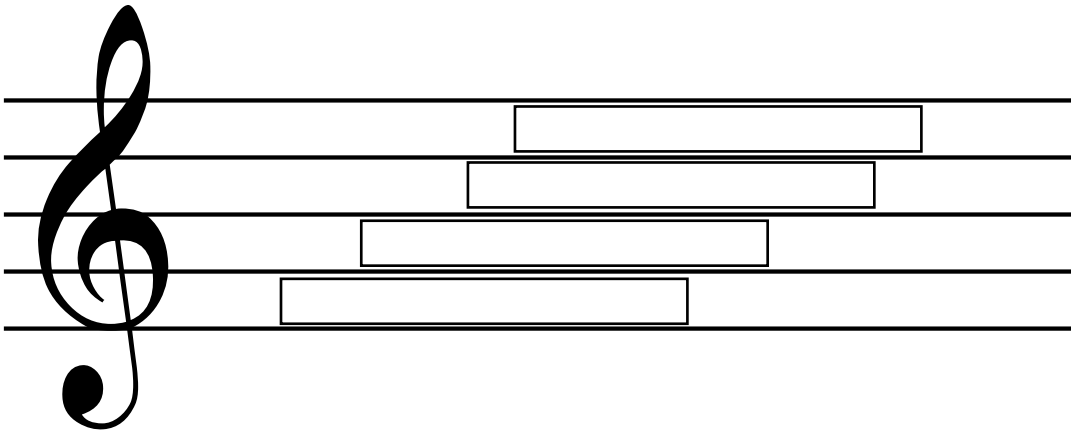

Number the spaces.

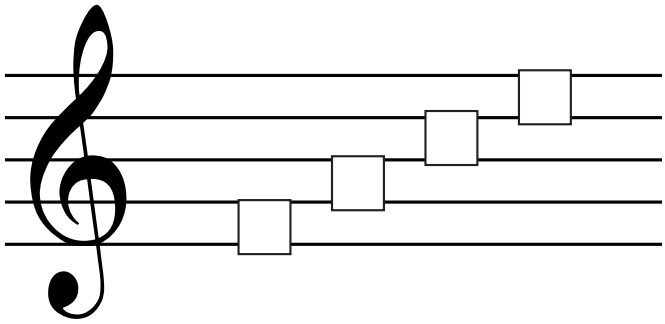

Name the notes on the spaces.

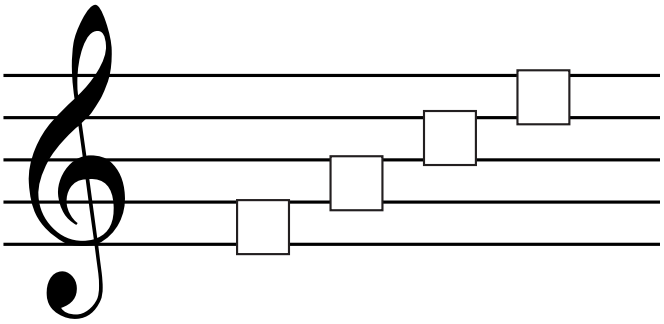

Draw the note on the correct space.

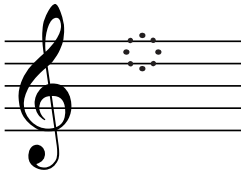

E

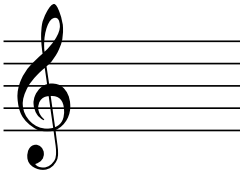

C

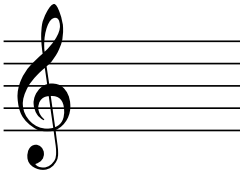

F

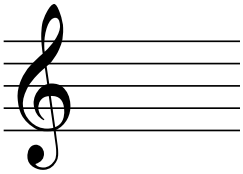

A

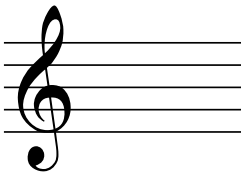

C

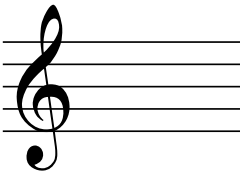

F

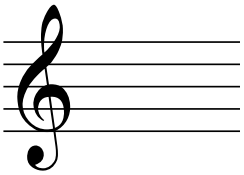

A

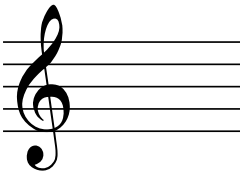

C

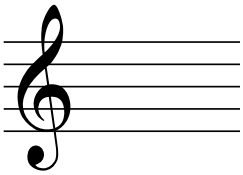

A

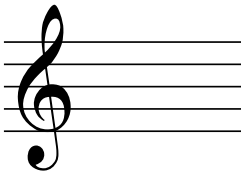

E

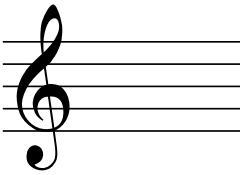

A

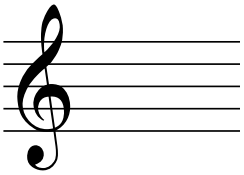

E

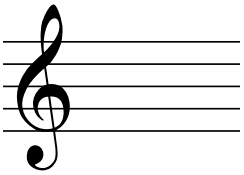

A

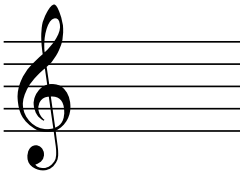

E

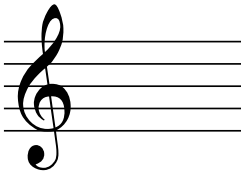

C

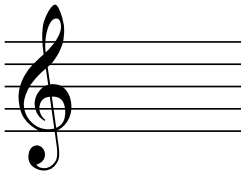

C

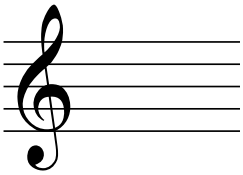

F

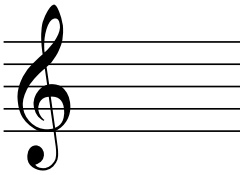

E

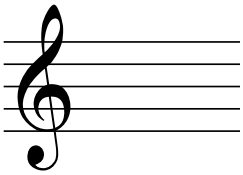

F

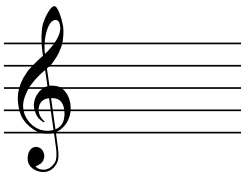

A

Staff Lesson 3 Practice

Choose the correct word spelled out of the notes on the staff.

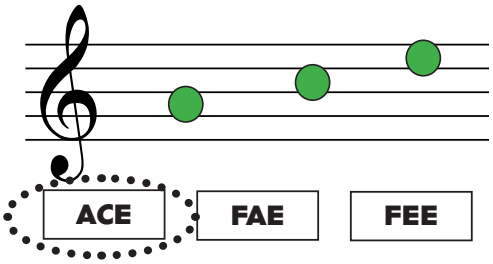

ACE FAE FEE

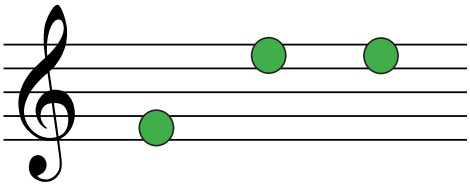

ACE FEE BEE

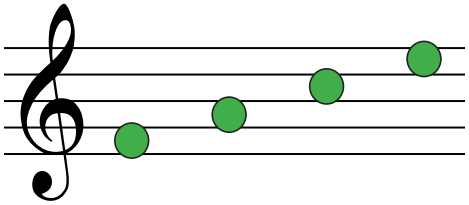

CAFE FAME FACE

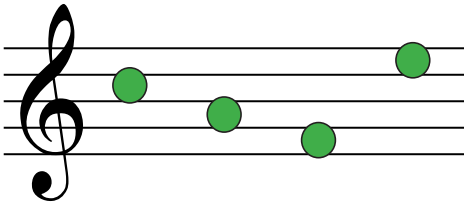

FACE CAFE CARE

Spell words out of the notes on the staff.

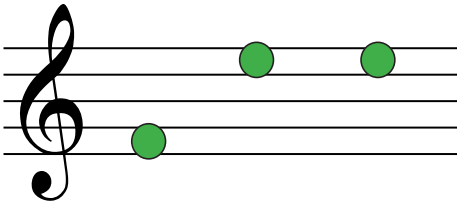

F _____ _____

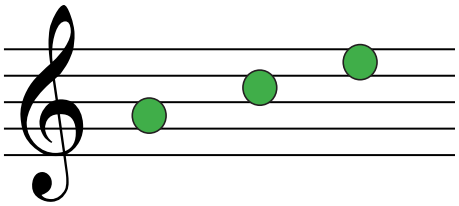

_____ _____ _____

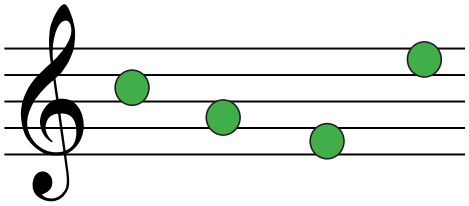

_____ _____ _____ _____

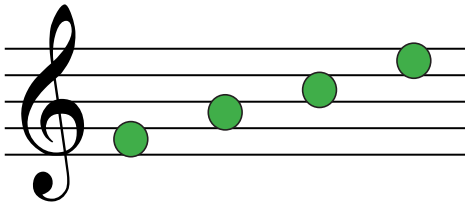

_____ _____ _____ _____

Write out the notes that spell the word below the staff.

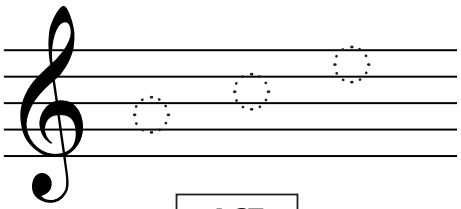

ACE

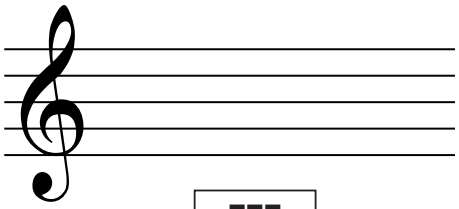

FEE

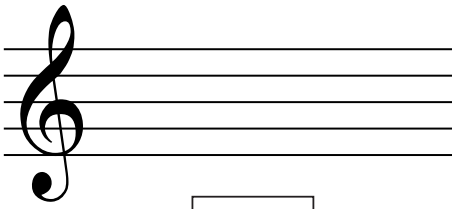

CAFE

Staff Lesson 3

Assess

Name the notes on the spaces of the treble staff.

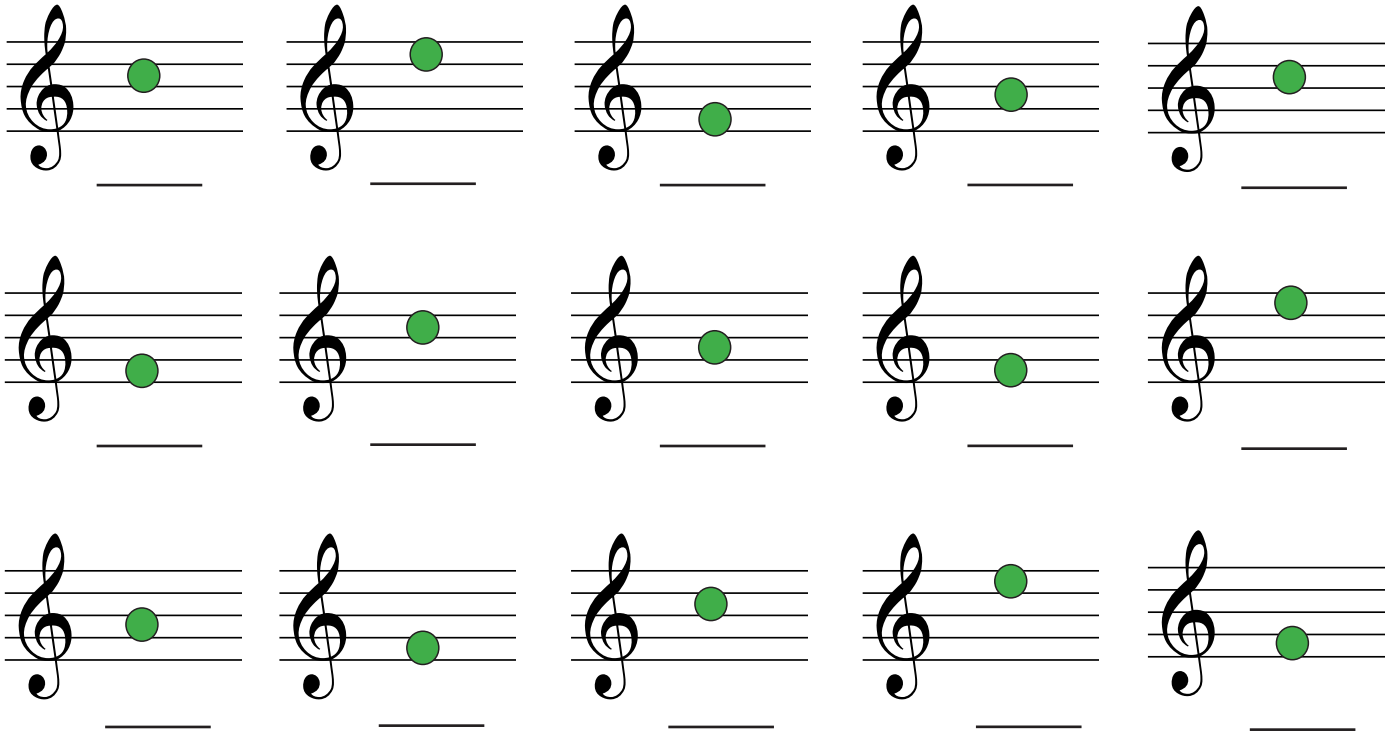

Draw the notes on the correct spaces.

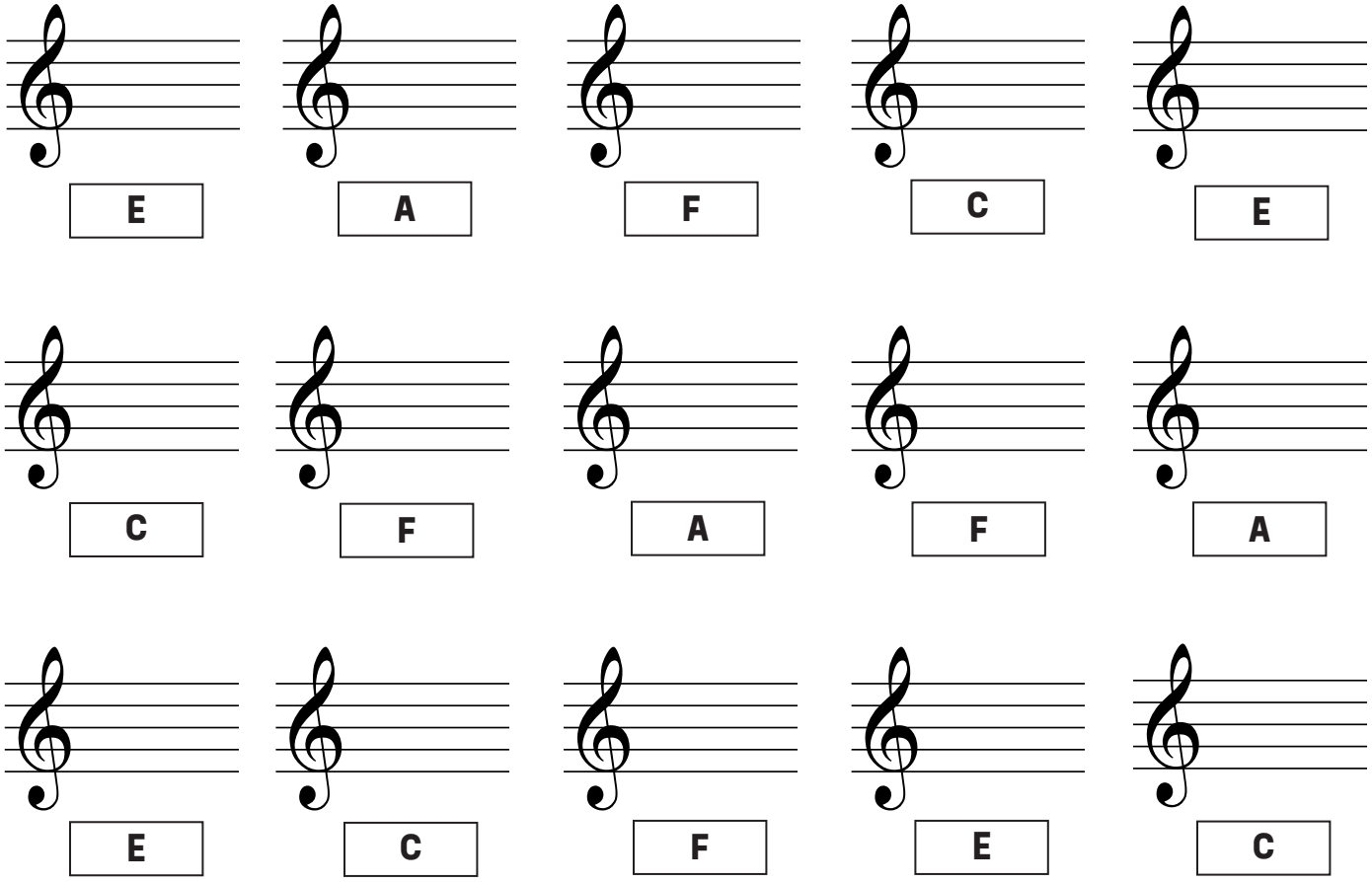

Name: _____

Middle C to G

C D E F G are the first five notes of the C major scale.

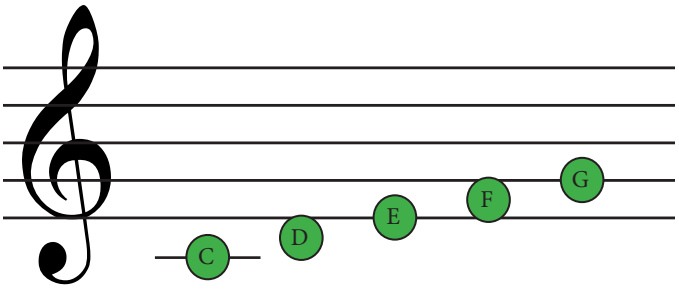

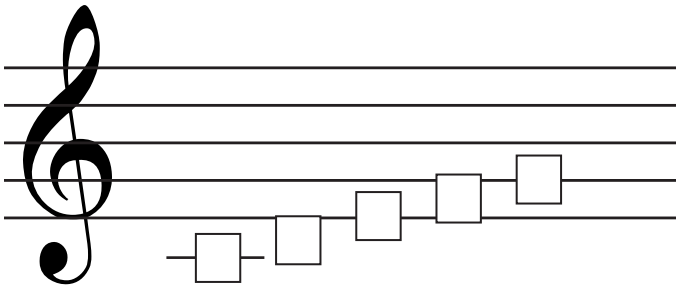

Write the correct note names in the boxes below.

This C uses a **ledger** line. A **ledger** line extends the staff to make sure that notes that are too high or too low still fit on the staff.

Trace the treble clef and practice writing C on the ledger lines.

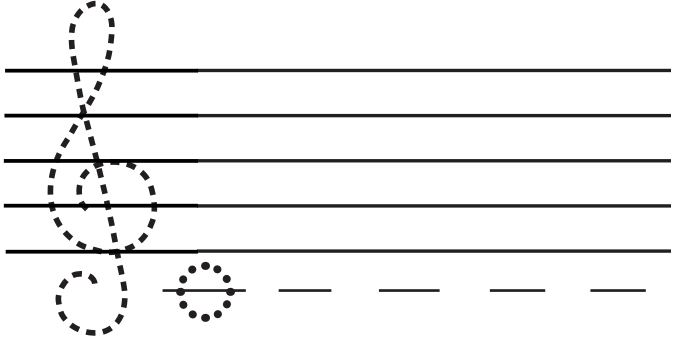

Now, trace the treble clef and write C on your own ledger lines.

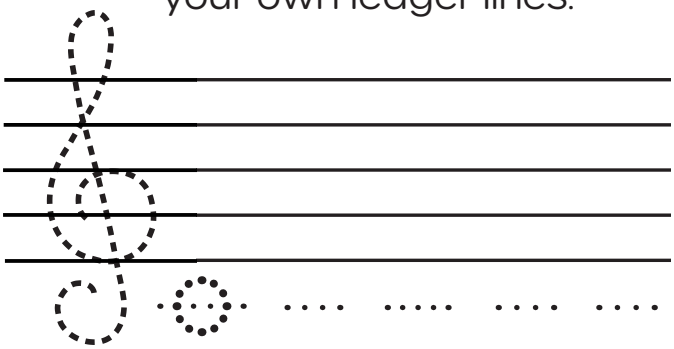

This C is also sometimes called **Middle C** because it is in middle of the piano.

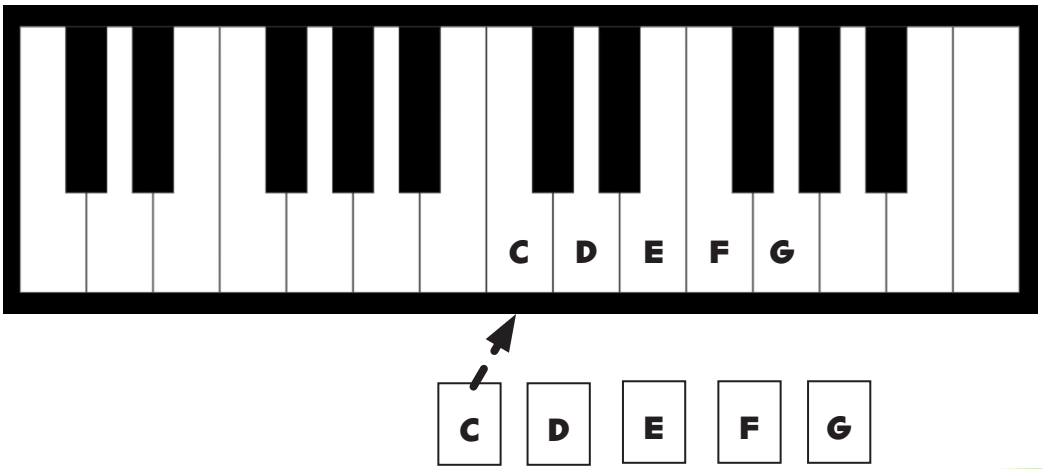

Beginning with middle C, draw an arrow from the correct note to the correct key on the piano.

Draw the note on the correct line or space on the staff. Only use the lines and spaces between **Middle C and G.**

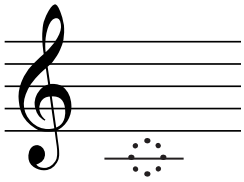

C

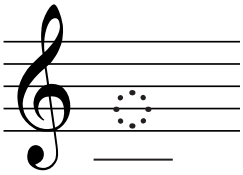

G

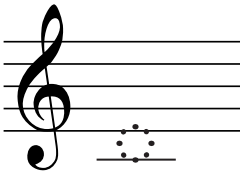

D

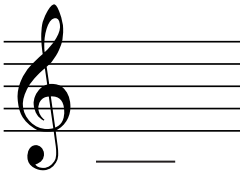

F

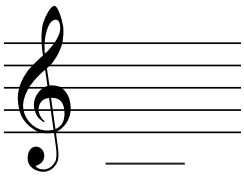

E

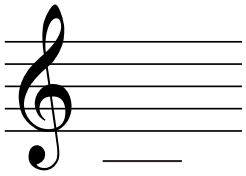

E

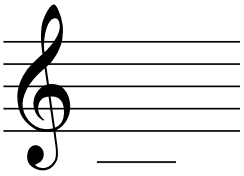

F

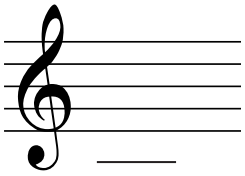

C

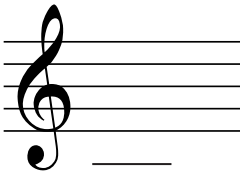

G

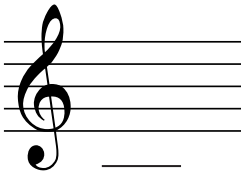

D

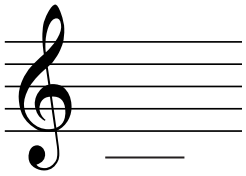

F

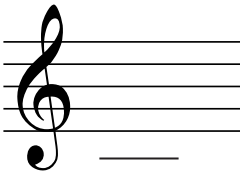

D

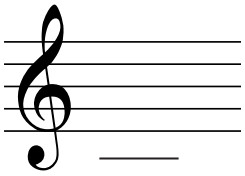

G

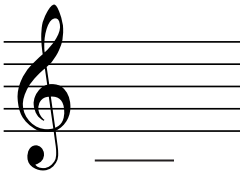

E

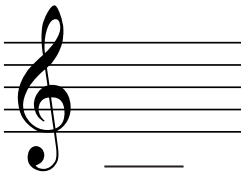

C

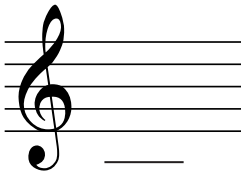

G

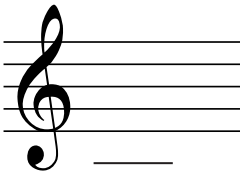

C

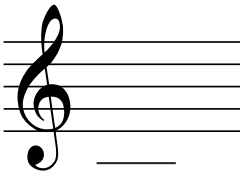

E

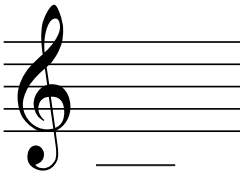

D

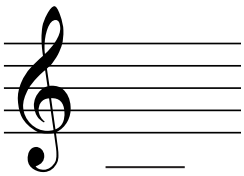

F

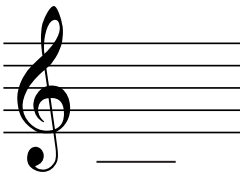

D

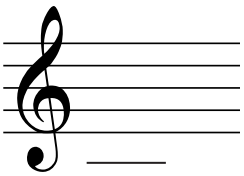

E

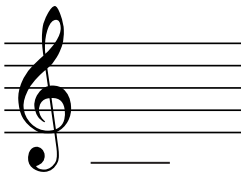

F

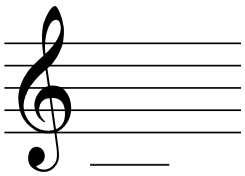

C

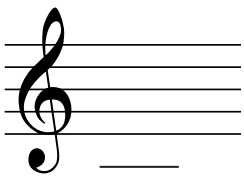

G

Fill in the Blanks

_____ are the first 5 notes of the C major scale.

Scale **CDEFG** **ABCDE**

A _____ line is used for the C below the staff.

Staff **Ledger** **Bar**

The C on a ledger line is sometimes called _____ C.

High **Strong** **Middle**

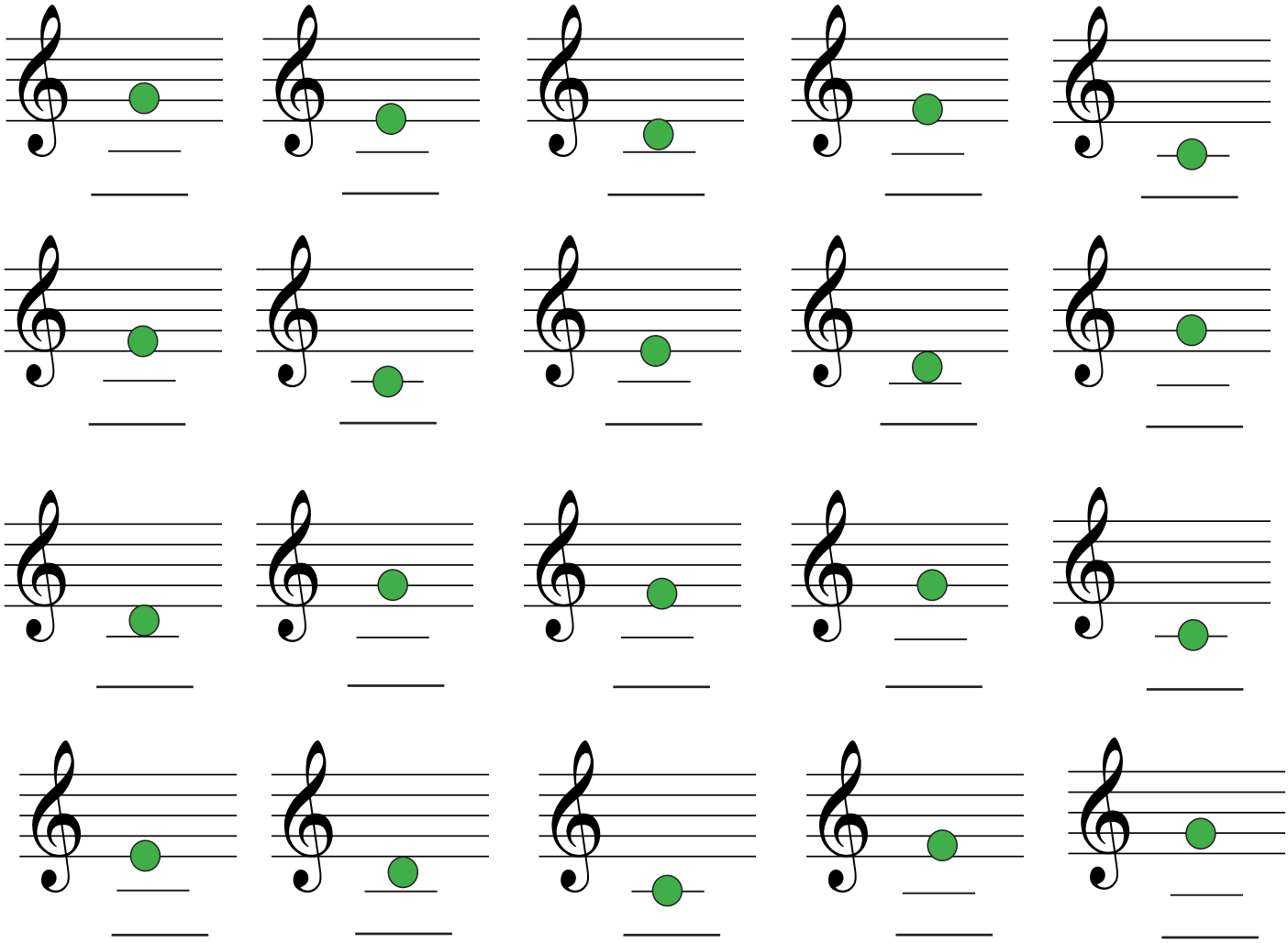

Name the notes on the treble staff.